Answers

To avoid wasting paper & ink, please do not print this page.

© Primary Stars Education

One more and one less

1 Draw a line to match one **more** number than the picture representation.

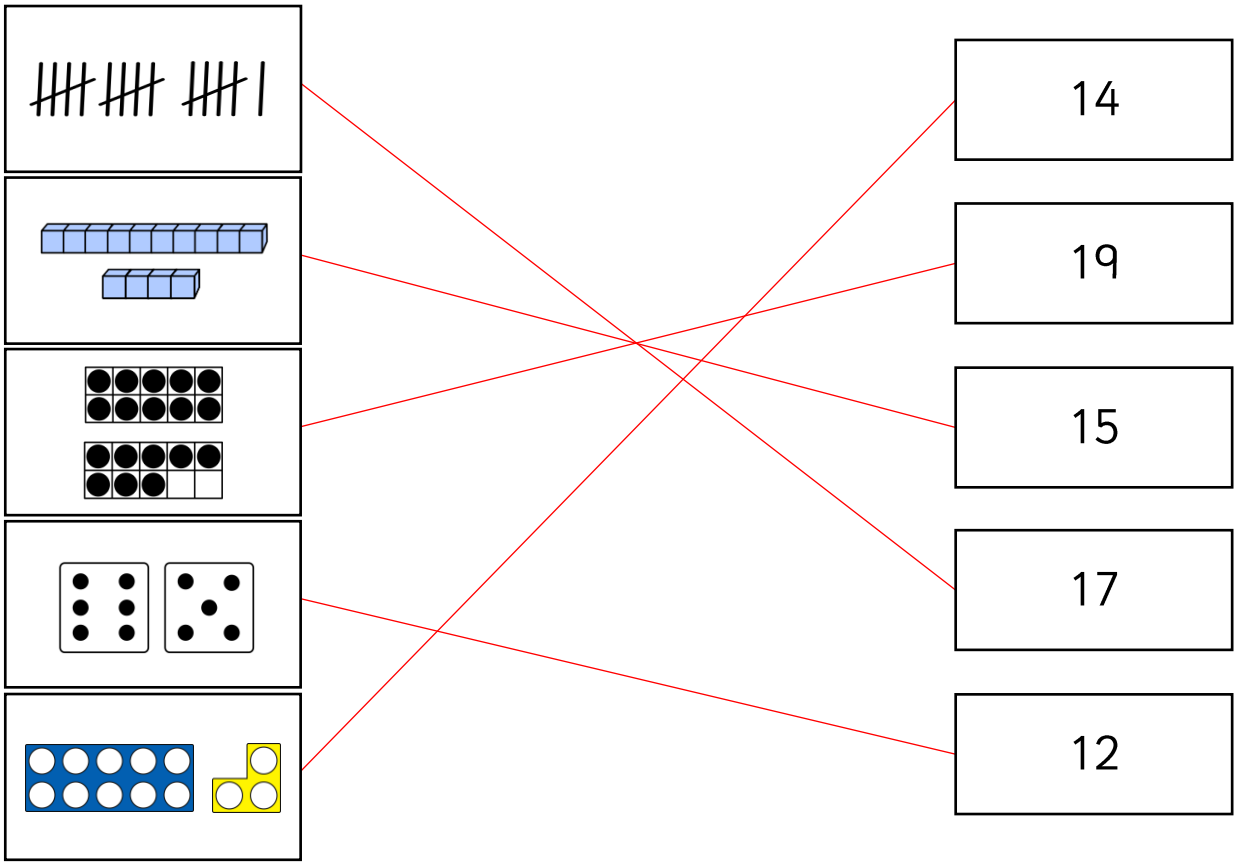

2 Draw a line to match one **less** number than the picture representation.

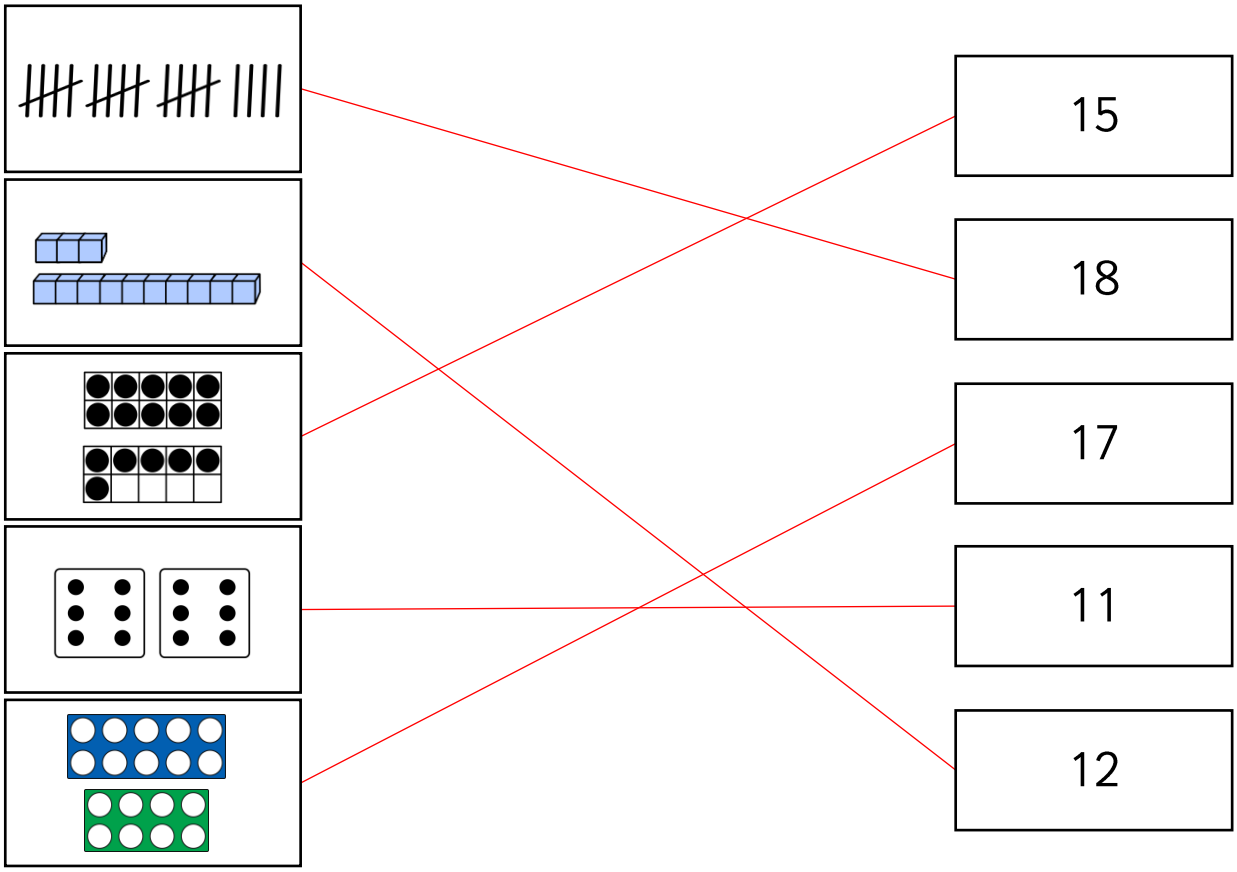

© Primary Stars Education

One more and one less

1 Complete to show one **more** and one **less**.

one less		one more
Representation of 10.	11	Representation of 12.
Representation of 14.	15	Representation of 16.
Representation of 18.	19	Representation of 20.

2 Complete to show one **more** and one **less**.

one less		one more
	17	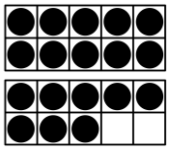
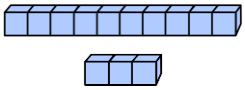	14	

3 There is a mistake in the picture representation below.

one less		one more
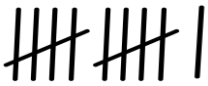	12	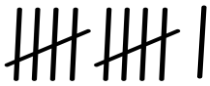

Explain what the mistake is and how it can be corrected.

The one less and one more picture representations are the same.

The one more picture should be representing the number 13 not 11.

© Primary Stars Education

One more and one less

1 Complete to show one **more** and one **less**.

one less		one more
15	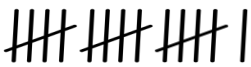	17
13	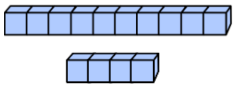	15
17	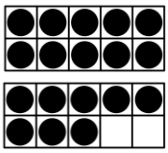	19
10	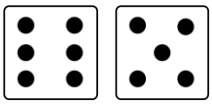	12

2 Complete to show one **more** and one **less**.

one less		one more
Representation of 10.	11	Representation of 12.
Representation of 15.	15	Representation of 16.

3 Complete to show one **more** and one **less**.

one less		one more
Representation of 12	13	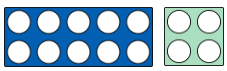
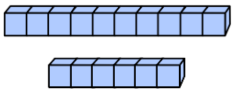	17	Representation of 18

© Primary Stars Education

One more and one less

1 Complete the number problems.

a I am one **more** than 3... I am the number 4.

b I am one **more** than 12... I am the number 13.

c I am one **less** than 8... I am the number 7.

d I am one **more** than 17... I am the number 18.

e I am one **more** than 15... I am the number 16.

2

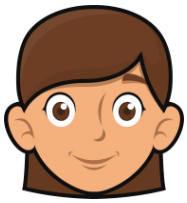

My cousin is one year older than me. I am one year older than my best friend who is 14.

How old is Beth? 15

How old is her cousin? 16

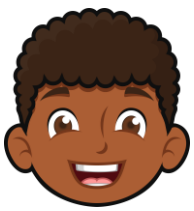

3 Dom thinks of a number.
One **more** than his number is 15.

14

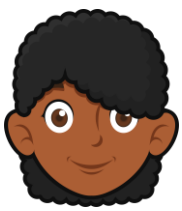

Asha thinks of a number.
One **less** than her number is 12.

13

Write Dom's and Asha's numbers in the thought bubbles.

© Primary Stars Education

One more and one less

1 Complete the table to show the starting number, one **more** and one **less**.

one less				one more
15	←	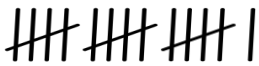	→	17
13	←	Representation of 14.	→	15
17	←	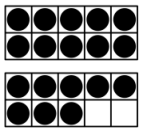	→	19
11	←	Representation of 12.	→	13

2 Complete to show one **more** and one **less**.

one less				one more
Representation of 15.	←	16	→	Representation of 17.
Representation of 12.	←	13	→	Representation of 14.

3 Complete to show one **more** and one **less**.

one less				one more
	←		→	
Children will create their own one more, one less picture representations.				
	←		→	

© Primary Stars Education

One more and one less

1

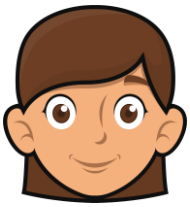

My sister is 14.
Our brother is one year younger.
Our cousin is one year older than my brother.
I am one year older than our cousin.

How old is...

Beth? 15 Her brother? 13 Her cousin? 14

2

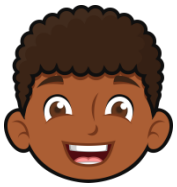

One **more** than twelve is less than one **less** than 14.

True ☐

False ☑

Explain how you know.

One more than 12 = 13. Ones less than 14 = 13. They are both equal.

3 Mark the answers with a tick (✓) or cross (X) and correct any mistakes.

a One **more** than 17 is 18. ☑ _____

b One **less** than twenty is eighteen. ☒ One less than twenty is nineteen

a One **less** than sixteen is fifteen. ☑ _____

4 One **less** than 12 is one **more** than 10 which is one **more** than 9.

5 One **more** than 17 is one **less** than 19 which is one **less** than 20.

© Primary Stars Education